Paper Reference(s)

6689

Edexcel GCE

Decision Mathematics D1

Advanced/Advanced Subsidiary

Friday 16 January 2004 – Afternoon

Time: 1 hour 30 minutes

Materials required for examination	Items included with question papers
Nil	Answer booklet

Candidates may use any calculator EXCEPT those with the facility for symbolic algebra, differentiation and/or integration. Thus candidates must NOT use calculators such as the Texas Instruments TI 89, TI 92, Casio CFX 9970G, Hewlett Packard HP 48G.

Instructions to Candidates

In the boxes on the answer book, write your centre number, candidate number, your surname, initials and signature.
When a calculator is used, the answer should be given to an appropriate degree of accuracy.

Information for Candidates

Full marks may be obtained for answers to ALL questions.
This paper has eight questions.

Advice to Candidates

You must ensure that your answers to parts of questions are clearly labelled.
You must show sufficient working to make your methods clear to the Examiner. Answers without working may gain no credit.

N17539A

This publication may only be reproduced in accordance with London Qualifications Limited copyright policy.
©2004 London Qualifications Limited

Write your answers in the D1 answer book for this paper.

---

1. Define the terms

(*a*) bipartite graph,

(2)

(*b*) alternating path,

(2)

(*c*) matching,

(1)

(*d*) complete matching.

(1)

---

2. A three-variable linear programming problem in x, y and z is to be solved. The objective is to maximise the profit P. The following tableau was obtained.

Basic variable	x	y	z	r	s	t	Value
s	3	0	2	0	1	$-\frac{2}{3}$	$\frac{2}{3}$
r	4	0	$\frac{7}{2}$	1	0	8	$\frac{9}{2}$
y	5	1	7	0	0	3	7
P	3	0	2	0	0	8	63

(*a*) State, giving your reason, whether this tableau represents the optimal solution.

(1)

(*b*) State the values of every variable.

(3)

(*c*) Calculate the profit made on each unit of y.

(2)

3.

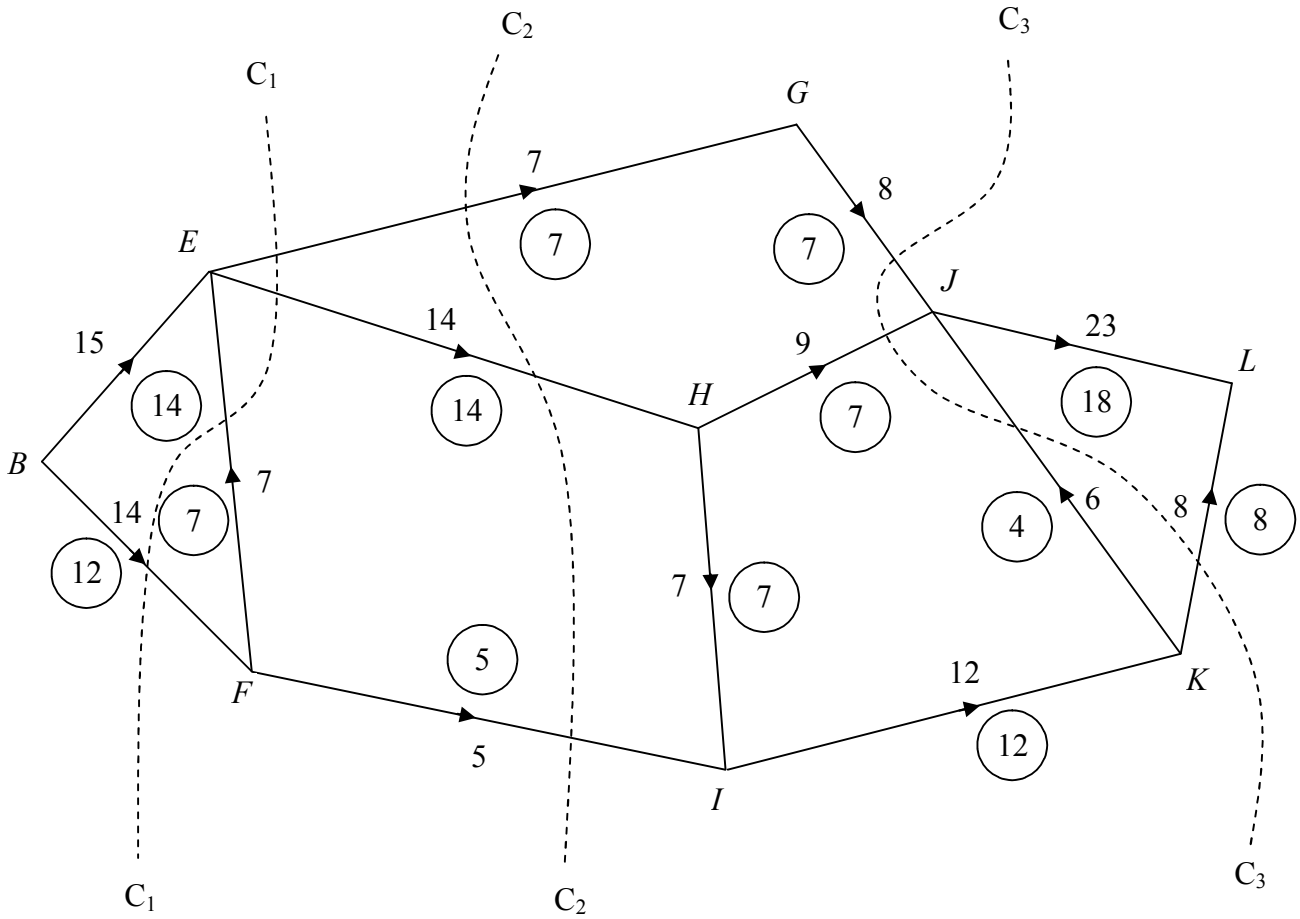

Figure 1

Figure 1 shows a network of roads represented by arcs. The capacity of the road represented by that arc is shown on each arc. The numbers in circles represent a possible flow of 26 from *B* to *L*.

Three cuts C_1, C_2 and C_3 are shown on Fig. 1.

(*a*) Find the capacity of each of the three cuts.

(3)

(*b*) Verify that the flow of 26 is maximal.

(1)

The government aims to maximise the possible flow from *B* to *L* by using one of two options.

Option 1: Build a new road from *E* to *J* with capacity 5.

or Option 2: Build a new road from *F* to *H* with capacity 3.

(*c*) By considering **both** options, explain which one meets the government's aim

(3)

4.

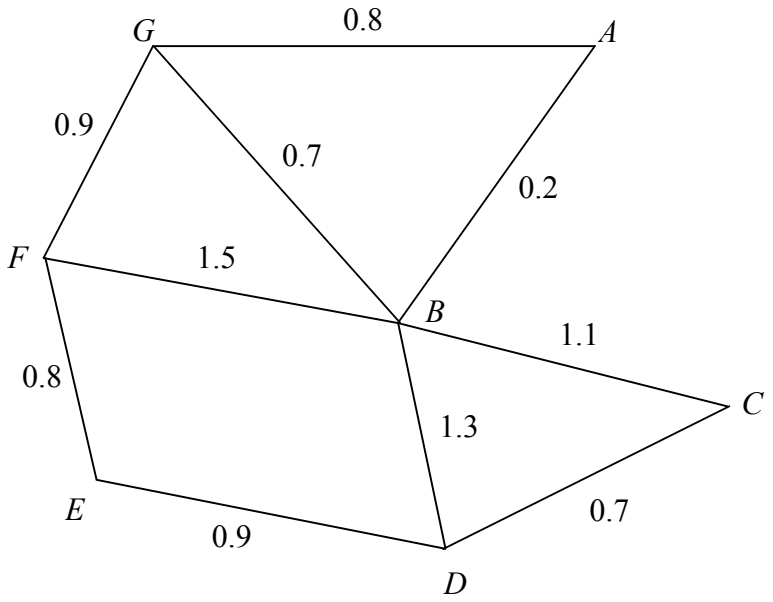

Figure 2

An engineer needs to check the state of a number of roads to see whether they need resurfacing. The roads that need to be checked are represented by the arcs in Fig. 2. The number on each arc represents the length of that road in km. To check all the roads, he needs to travel along each road at least once. He wishes to minimise the total distance travelled.

The engineer's office is at G, so he starts and ends his journey at G.

(a) Use an appropriate algorithm to find a route for the engineer to follow. State your route and its length.

(6)

The engineer lives at D. He believes he can reduce the distance travelled by starting from home and inspecting all the roads on the way to his office at G.

(b) State whether the engineer is correct in his belief. If so, calculate how much shorter his new route is. If not, explain why not.

(3)

5.

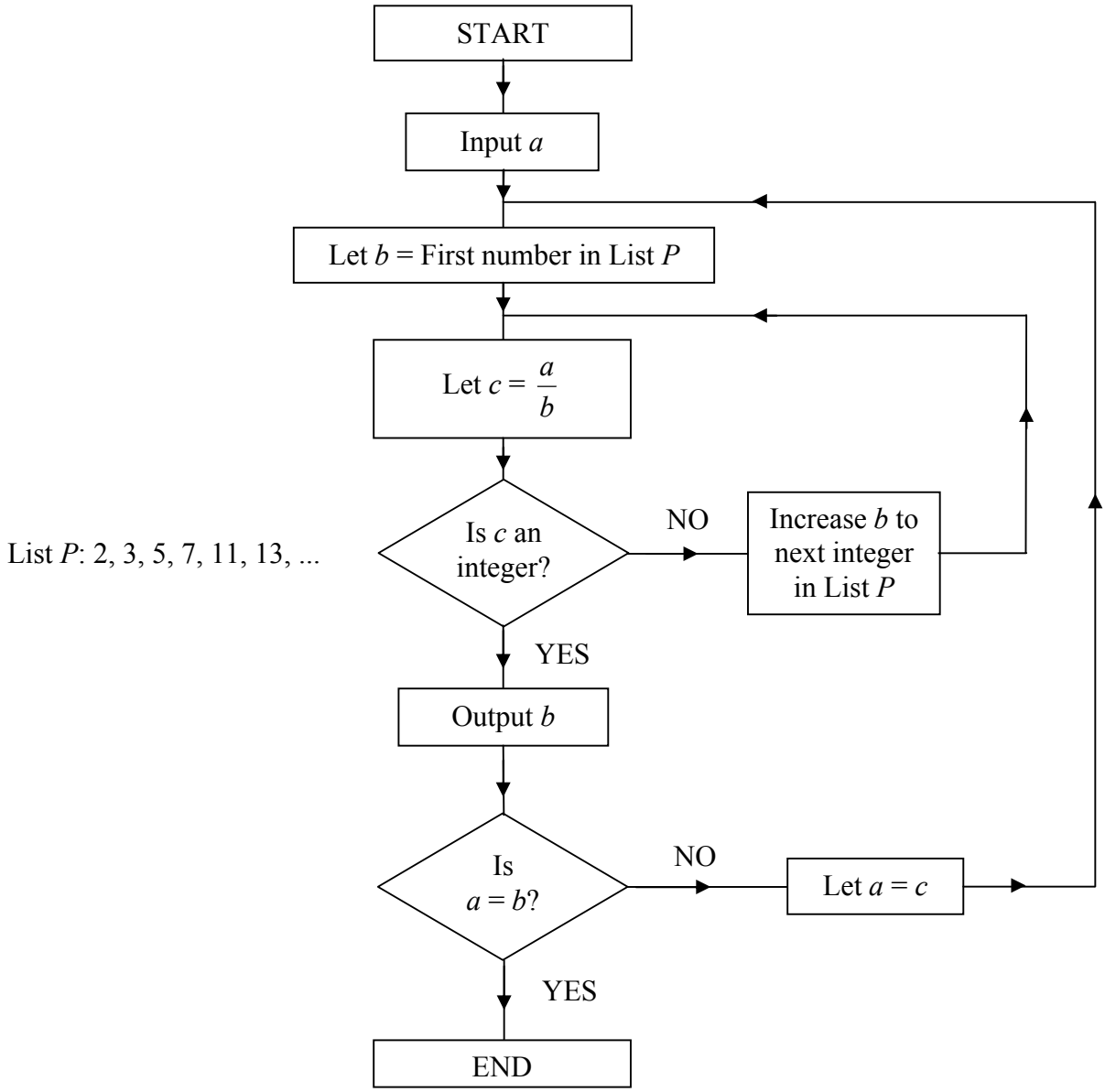

Figure 3 describes an algorithm in the form of a flow chart, where a is a positive integer.

Figure 3

List P, which is referred to in the flow chart, comprises the prime numbers 2, 3, 5, 7, 11, 13, 17, ...

(a) Starting with $a = 90$, implement this algorithm. Show your working in the table in the answer book.

(7)

(b) Explain the significance of the output list.

(2)

(c) Write down the final value of c for **any** initial value of a.

(1)

6.

	A	*B*	*C*	*D*	*E*	*F*
A	–	7	3	–	8	11
B	7	–	4	2	–	7
C	3	4	–	5	9	–
D	–	2	5	–	6	3
E	8	–	9	6	–	–
F	11	7	–	3	–	–

The matrix represents a network of roads between six villages *A*, *B*, *C*, *D*, *E* and *F*. The value in each cell represents the distance, in km, along these roads.

(*a*) Show this information on the diagram in the answer book.

(2)

(*b*) Use Kruskal's algorithm to determine the minimum spanning tree. State the order in which you include the arcs and the length of the minimum spanning tree. Draw the minimum spanning tree.

(5)

(*c*) Starting at *D*, use Prim's algorithm on the matrix given in the answer book to find the minimum spanning tree. State the order in which you include the arcs.

(3)

7. Becky's bird food company makes two types of bird food. One type is for bird feeders and the other for bird tables. Let x represent the quantity of food made for bird feeders and y represent the quantity of food made for bird tables. Due to restrictions in the production process, and known demand, the following constraints apply.

$$x + y \leq 12,$$

$$y < 2x,$$

$$2y \geq 7,$$

$$y + 3x \geq 15.$$

(*a*) On the axes provided, show these constraints and label the feasible region R.

(5)

The objective is to minimise $C = 2x + 5y$.

(*b*) Solve this problem, making your method clear. Give, as fractions, the value of C and the amount of each type of food that should be produced.

(4)

Another objective (for the same constraints given above) is to maximise $P = 3x + 2y$, where the variables must take integer values.

(*c*) Solve this problem, making your method clear. State the value of P and the amount of each type of food that should be produced.

(4)

8.

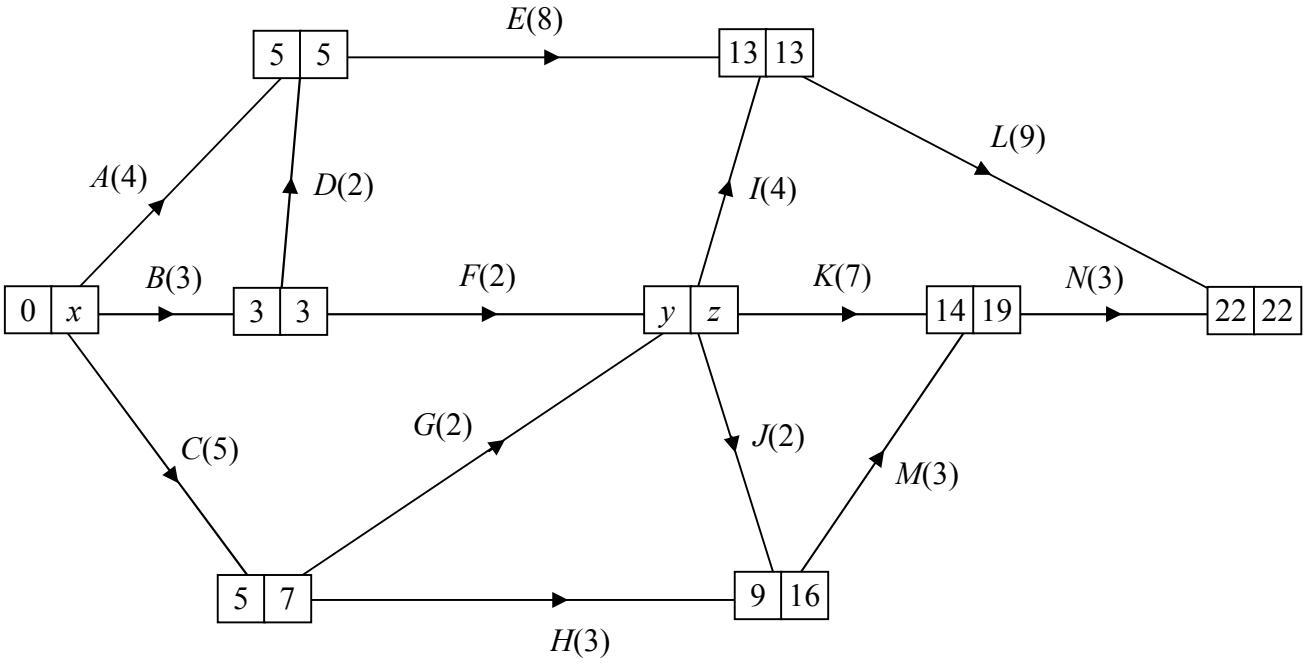

Figure 4

A trainee at a building company is using critical path analysis to help plan a project. Figure 4 shows the trainee's activity network. Each activity is represented by an arc and the number in brackets on each arc is the duration of the activity, in hours.

(*a*) Find the values of x, y and z.

(3)

(*b*) State the total length of the project and list the critical activities.

(2)

(*c*) Calculate the total float time on

(i) activity N,

(ii) activity H.

(3)

The trainee's activity network is checked by the supervisor who finds a number of errors and omissions in the diagram. The project should be represented by the following precedence table.

Activity	Must be preceded by:	Duration
A	–	4
B	–	3
C	–	5
D	*B*	2
E	*A*, *D*	8
F	*B*	2
G	*C*	2
H	*C*	3
I	*F*, *G*	4
J	*F*, *G*	2
K	*F*, *G*	7
L	*E*, *I*	9
M	*H*, *J*	3
N	*E*, *I*, *K*, *M*	3
P	*E*, *I*	6
Q	*H*, *J*	5
R	*Q*	7

(*d*) By adding activities and dummies amend the diagram in the answer book so that it represents the precedence table. (The **durations** of activities *A*, *B*, ..., *N* are all correctly given on the diagram in the answer book.)

(4)

(*e*) Find the total time needed to complete this project.

(2)

END